Welche Zahl ist dargestellt?

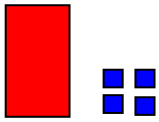

11

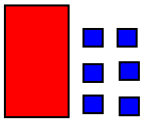

17

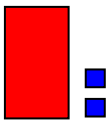

19

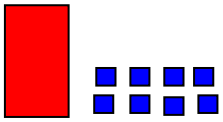

12

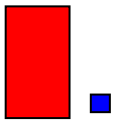

15

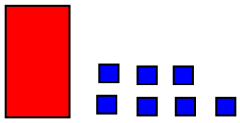

18

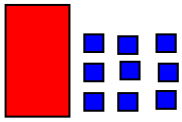

14

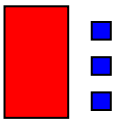

20

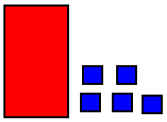

13

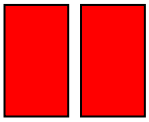

16

Glöckler